Cambridge International AS & A Level

Cambridge Assessment International Education
Cambridge International Advanced Subsidiary and Advanced Level

GEOGRAPHY **9696/32**

Paper 3 Advanced Physical Geography Options **May/June 2019**

INSERT

1 hour 30 minutes

8265089779–I

READ THESE INSTRUCTIONS FIRST

This Insert contains all the resources referred to in the questions.

This document consists of **5** printed pages and **3** blank pages.

DC (LK/TP) 166020/2
© UCLES 2019

Cambridge Assessment International Education

[Turn over

https://xtremepape.rs/

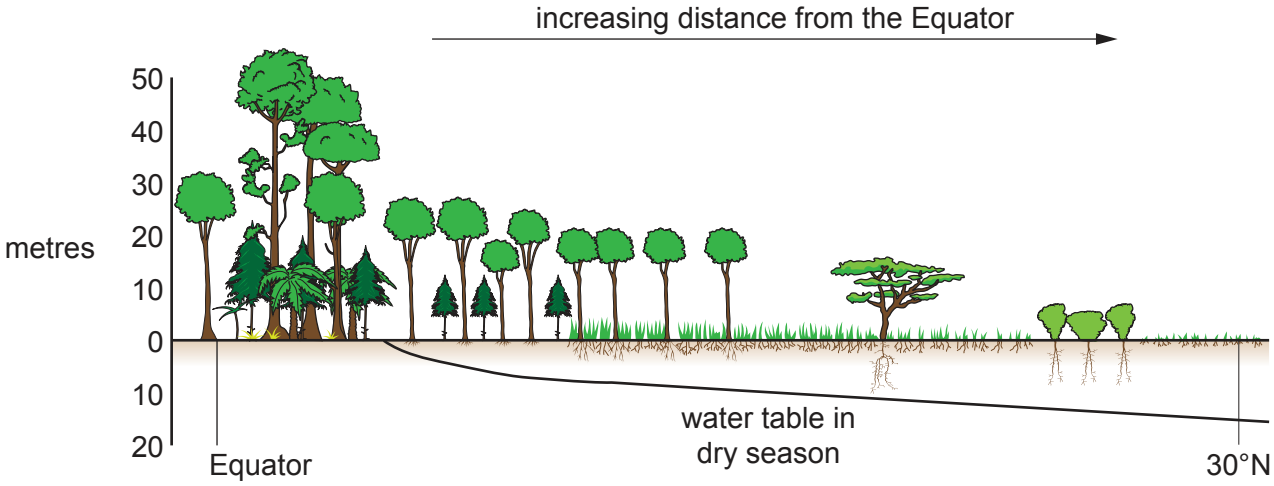

Fig. 1.1 for Question 1

Changes in tropical vegetation with distance from the Equator

https://xtremepape.rs/

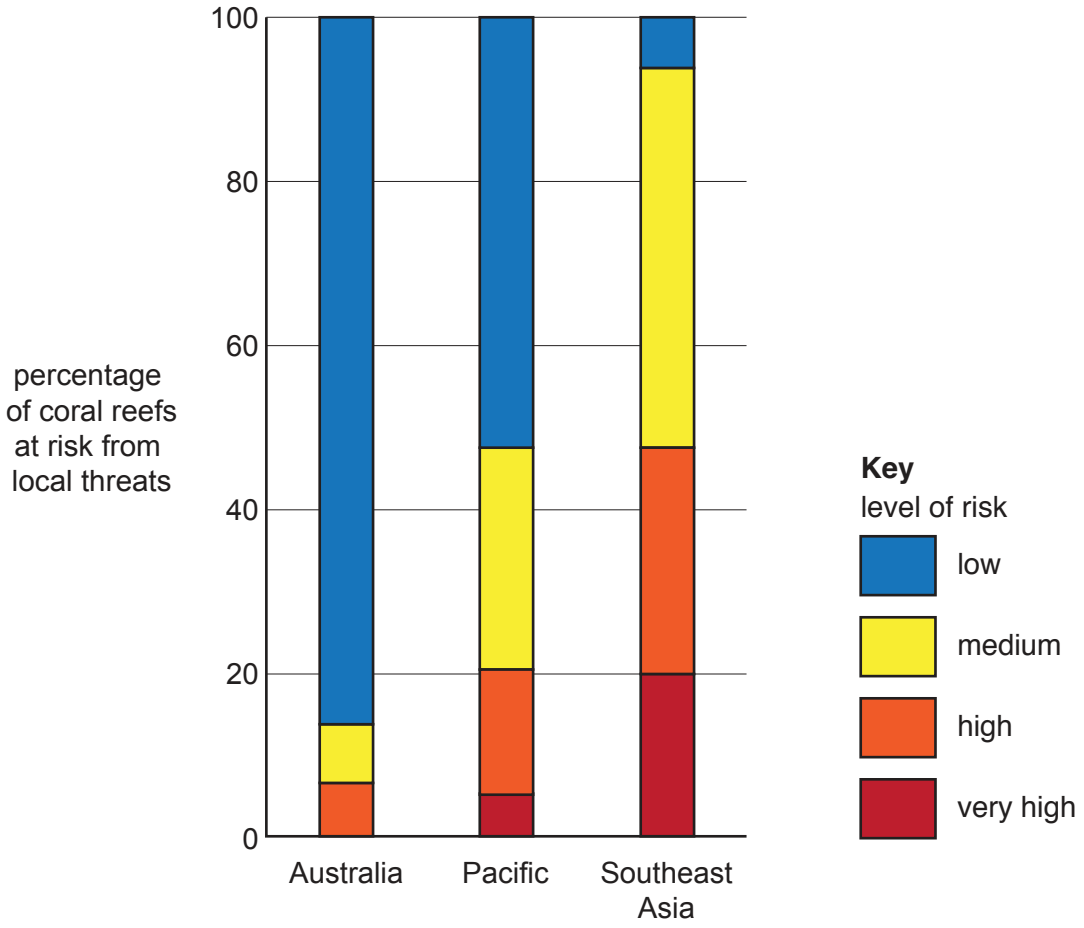

Fig. 4.1 for Question 4

Level of risk to coral reefs from local threats for three world regions

Level of risk consists of three local threats: overfishing, pollution and physical damage.

https://xtremepape.rs/

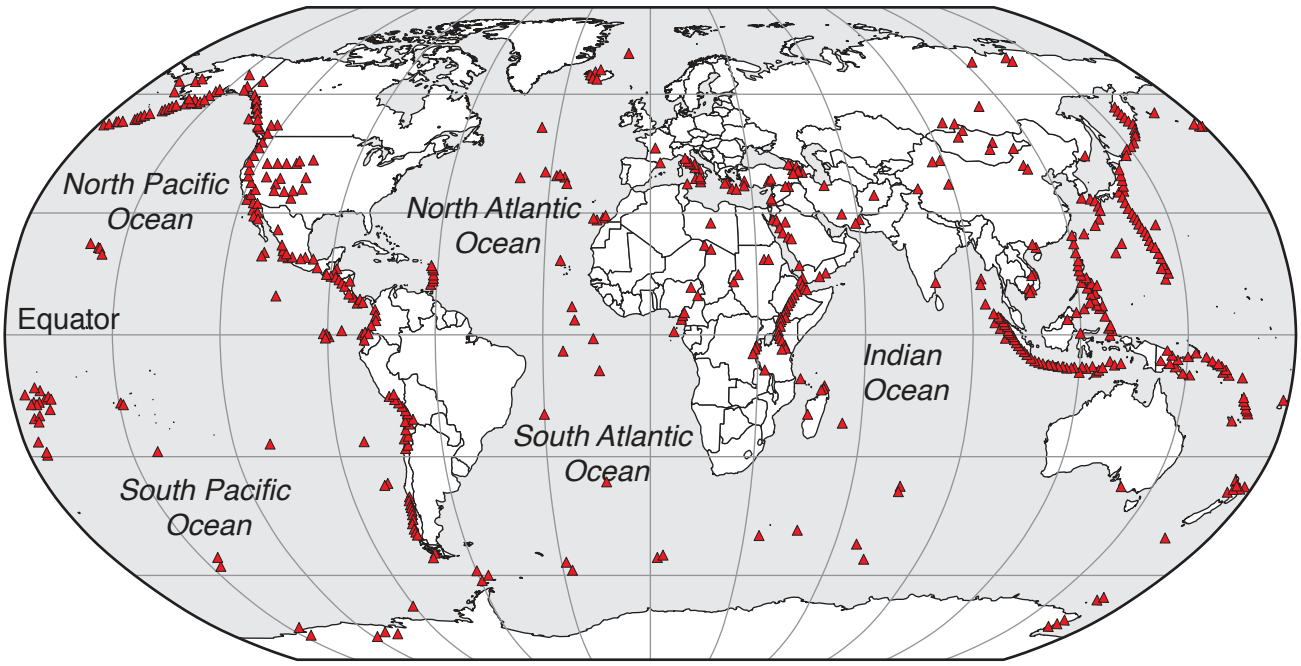

Fig. 7.1 for Question 7

The global distribution of volcanoes

Key

▲ volcano

https://xtremepape.rs/

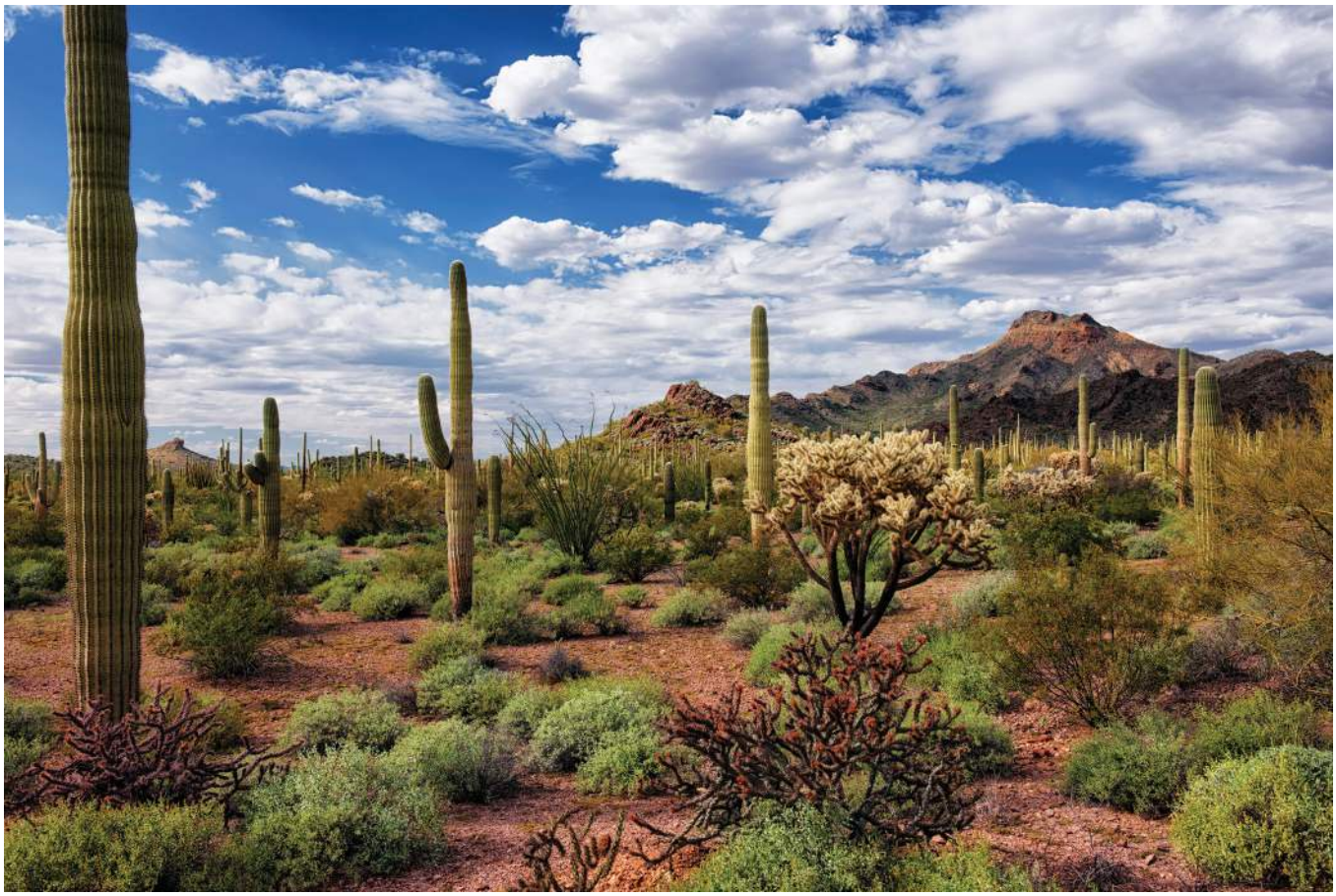

Fig. 10.1 for Question 10

Vegetation in the Sonoran Desert, USA

© UCLES 2019

https://xtremepape.rs/

BLANK PAGE

© UCLES 2019

https://xtremepape.rs/

BLANK PAGE

https://xtremepape.rs/

BLANK PAGE

Permission to reproduce items where third-party owned material protected by copyright is included has been sought and cleared where possible. Every reasonable effort has been made by the publisher (UCLES) to trace copyright holders, but if any items requiring clearance have unwittingly been included, the publisher will be pleased to make amends at the earliest possible opportunity.

To avoid the issue of disclosure of answer-related information to candidates, all copyright acknowledgements are reproduced online in the Cambridge Assessment International Education Copyright Acknowledgements Booklet. This is produced for each series of examinations and is freely available to download at www.cambridgeinternational.org after the live examination series.

Cambridge Assessment International Education is part of the Cambridge Assessment Group. Cambridge Assessment is the brand name of the University of Cambridge Local Examinations Syndicate (UCLES), which itself is a department of the University of Cambridge.

© UCLES 2019

https://xtremepape.rs/